SCRATCHING THE SURFACE – RED

	Measure your solid. Label your measurements.	Find the surface area of the solid. Show your work.
Prism _____	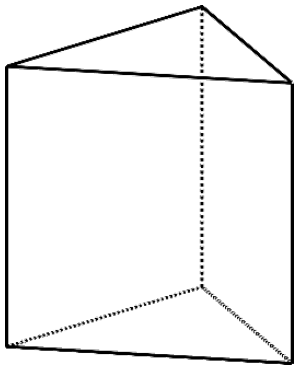	
(Circular Prism) _____	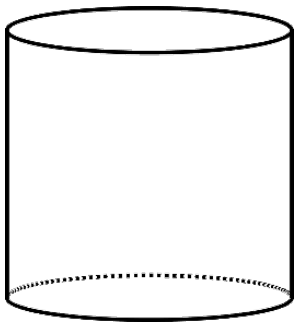	

<u>Prism Reflection</u>: Do you notice any patterns **when finding the surface area** of the prisms? If so, what pattern did you notice?

Using words, write a formula for the surface area of a prism.	

SCRATCHING THE SURFACE – RED

	Measure your solid. Label your measurements.	Find the surface area of the solid. Show your work.
Pyramid _____	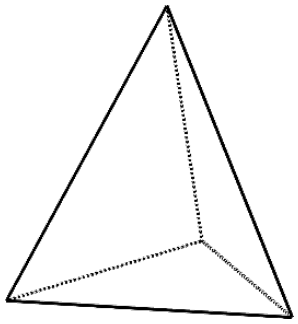	
Pyramid _____	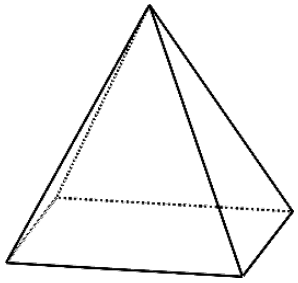	

<u>Pyramid Reflection</u>: Do you notice any patterns **when finding the surface area** of the pyramids? If so, what pattern did you notice?

Using words, write a formula for the surface area of a pyramid.	

SCRATCHING THE SURFACE – RED

	Measure your solid. Label your measurements.	Find the surface area of the solid. Show your work.
Prism _____	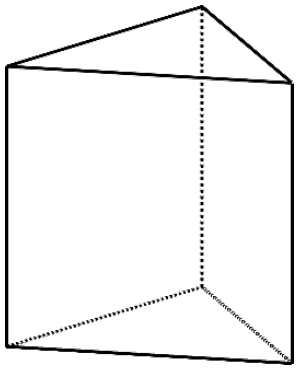	
(Circular Prism) _____	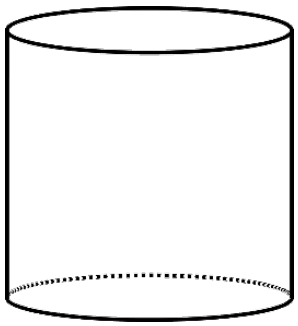	

<u>Prism Reflection</u>: Do you notice any patterns **when finding the surface area** of the prisms? If so, what pattern did you notice?

Using words, write a formula for the surface area of a prism.	

SCRATCHING THE SURFACE – RED

	Measure your solid. Label your measurements.	Find the surface area of the solid. Show your work.
Pyramid _____	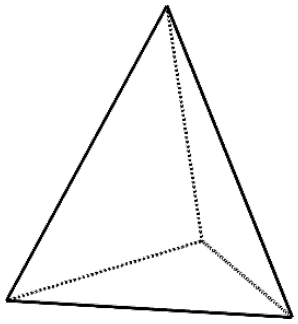	
Pyramid _____	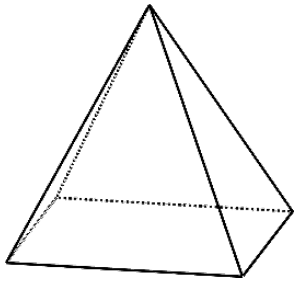	

<u>Pyramid Reflection</u>: Do you notice any patterns **when finding the surface area** of the pyramids? If so, what pattern did you notice?

Using words, write a formula for the surface area of a pyramid.	